ACTIVITY PAGE

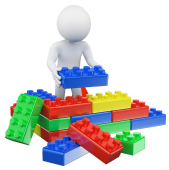

Does track 1, 2, or 3 lead to the bricks?

A: .....

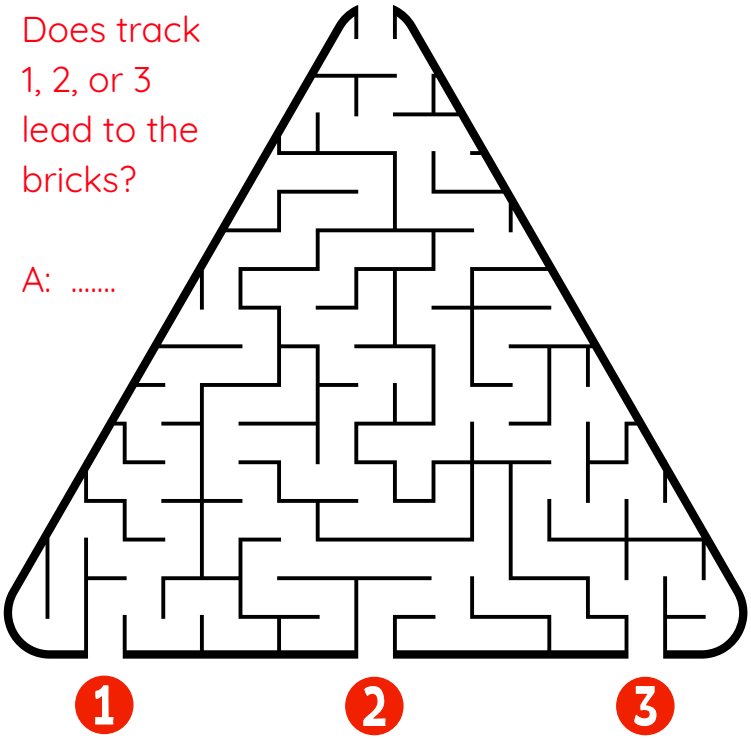

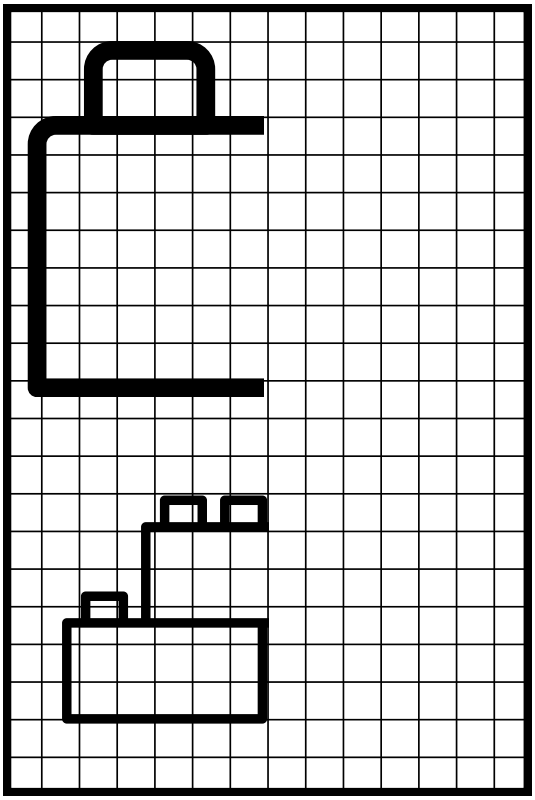

Using the grid can you complete the drawing of the bricks?

Mini Word Search!

s	a	a	a	f	t	e	n
t	e	u	u	u	i	u	o
w	i	v	t	n	t	v	n
o	g	t	e	i	f	u	e
m	h	h	m	n	o	m	t
n	t	r	n	e	u	n	w
a	u	e	t	u	r	m	o
n	a	e	u	t	s	i	x

one
two
three
four

five
six
seven
eight

nine
ten

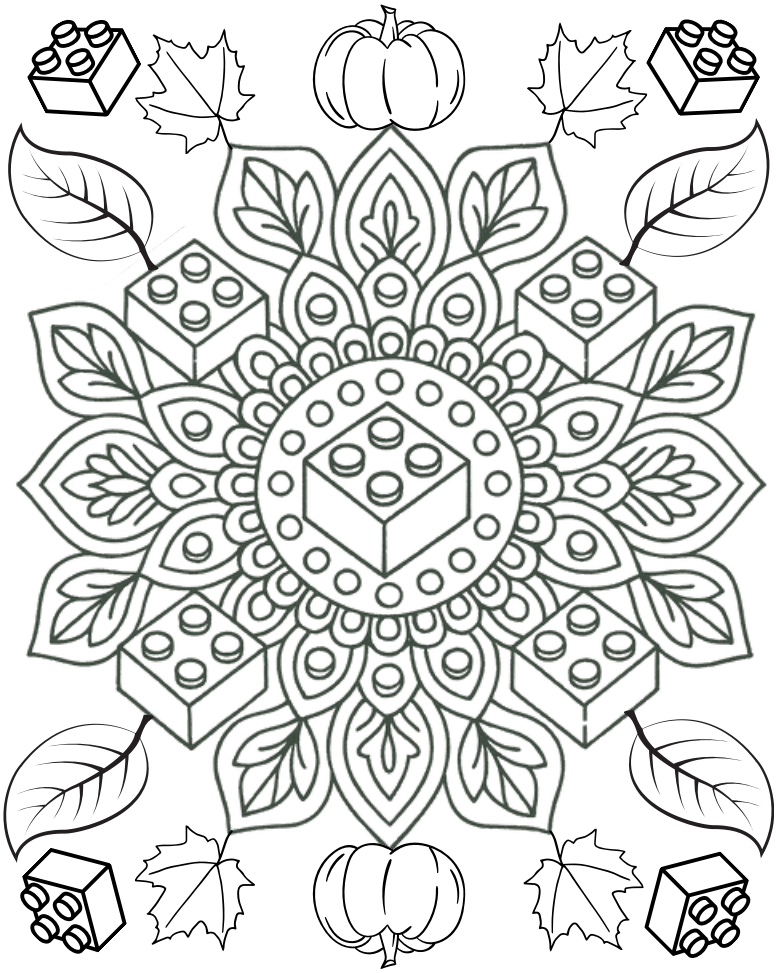

Colour me in!

Which track leads to the brick?

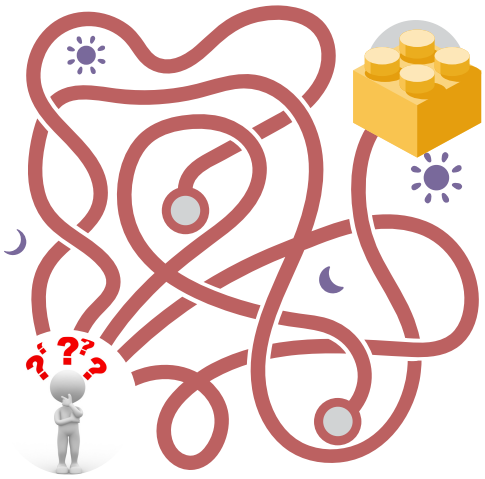

HOUSE OF BRICKS

www.houseofbricks.co.nz

Corporate
Education
Community